27.

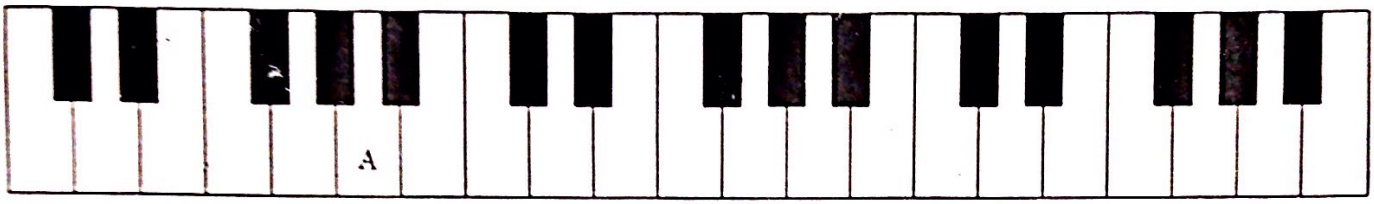

The white key between the two upper keys of the group of three black keys is A.

Mark all of the A's on this keyboard.

28.

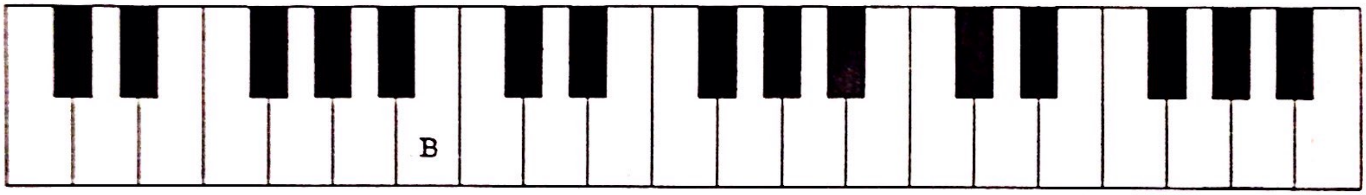

The white key to the right of the group of three black keys is B.

Mark all of the B's on this keyboard.

29.

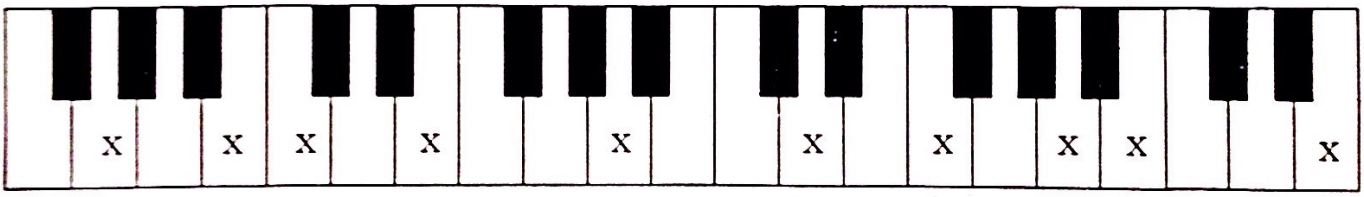

Write the letter names of the keys marked x.

30.

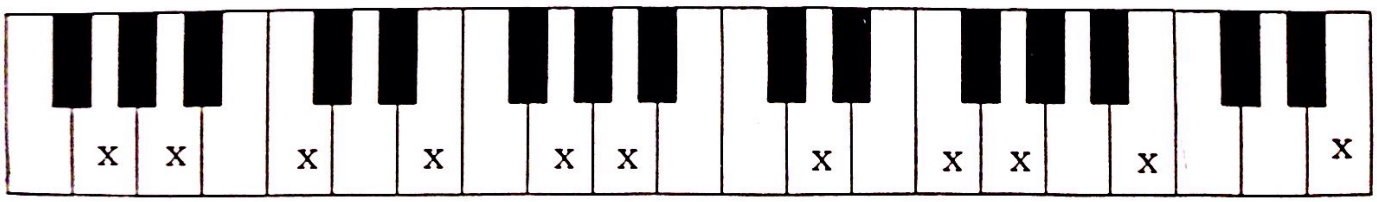

Write the letter names of the keys marked x.

Scanned by CamScanner